площади фигур

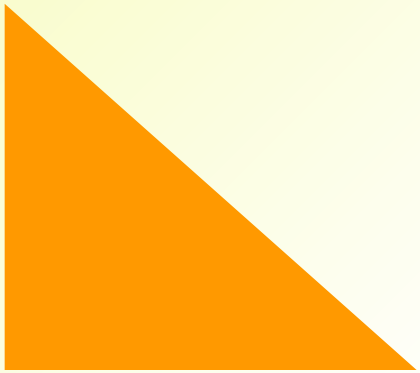

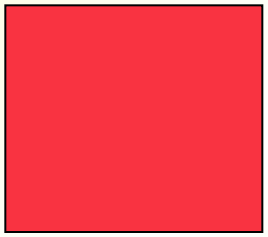

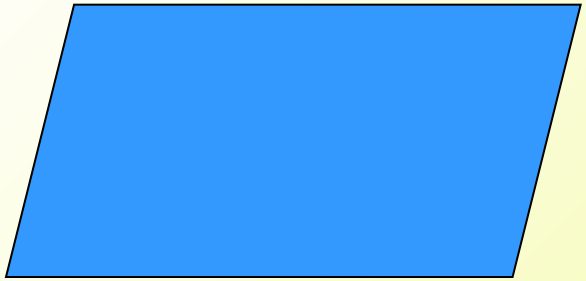

Ответьте на вопросы теста

$1) S = \frac{1}{2}ab;$

$2) S = a^2;$

$3) S = ah.$

$1) S = ah;$

$2) S = \frac{a+b}{2}h;$

$3) S = ab.$

$1) S = \frac{1}{2}ah;$

$2) S = ab;$

$3) S = \frac{1}{2}d_1 d_2.$

Ответы: 1) 3.1.2. 2) 1.2.3. 3) 1.3.

Вычислите площади треугольника t, параллелограмма p.

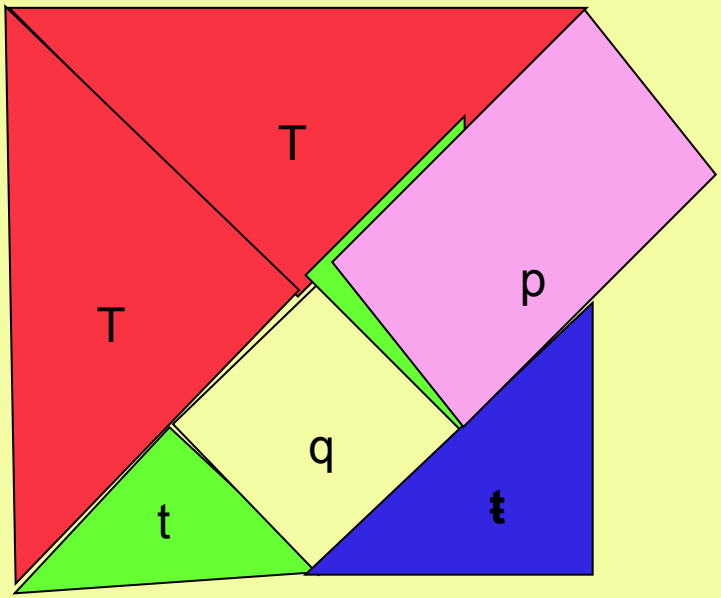

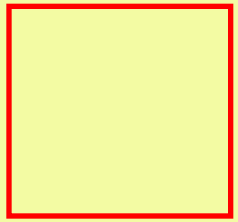

Sq = 1

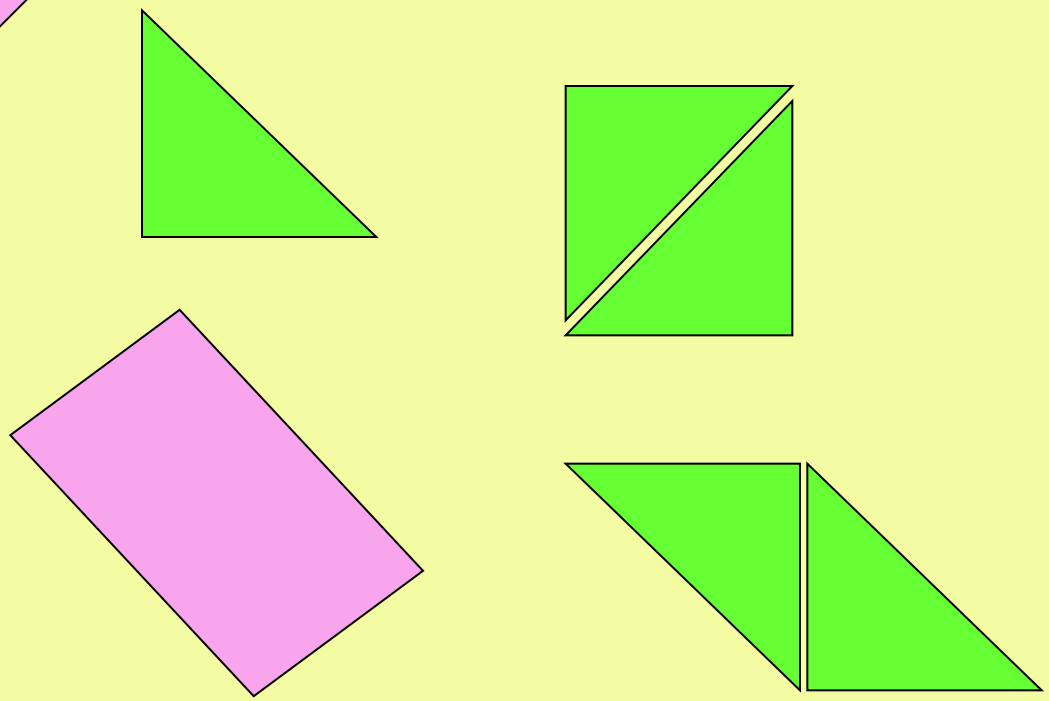

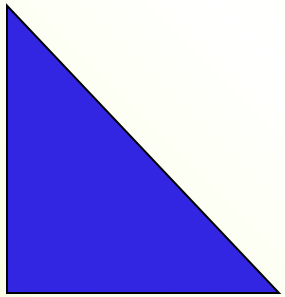

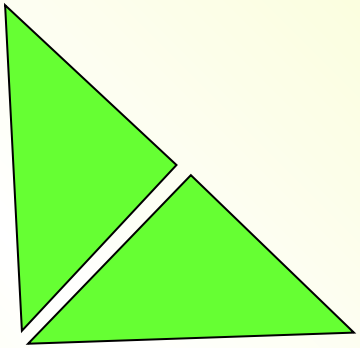

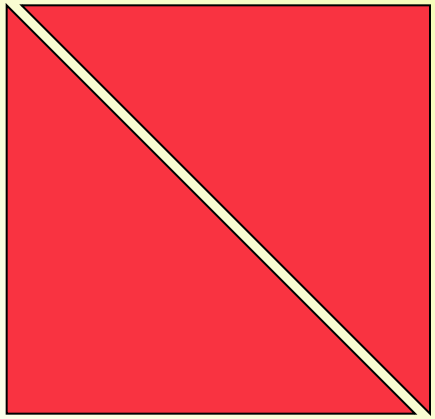

$S = 1$

$S = 4$

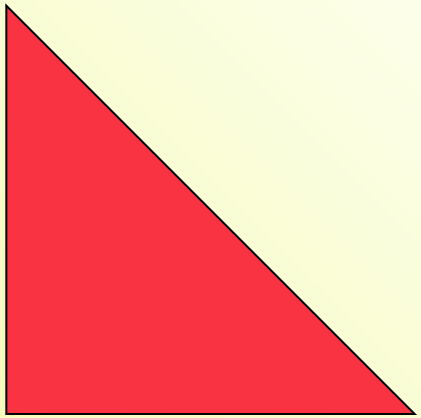

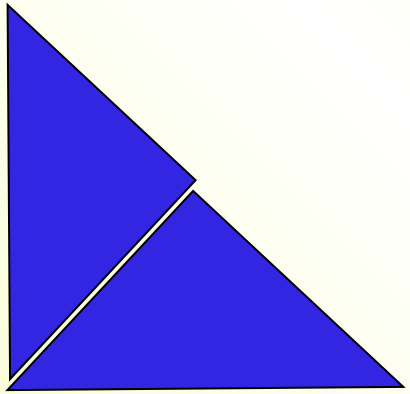

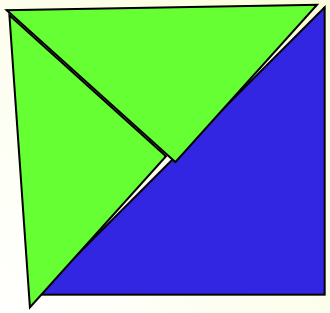

$S_T = 2$

$S = 2$

Вычислите площади

треугольников, составленных из трех фигур

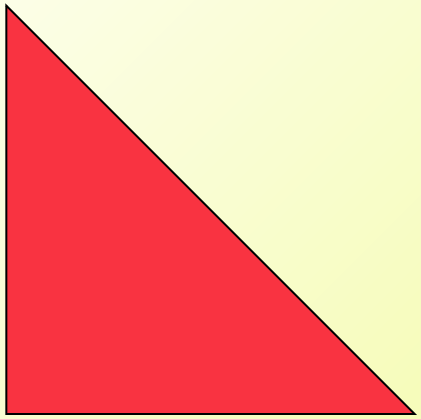

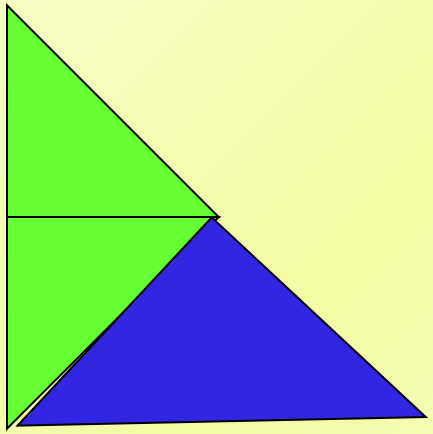

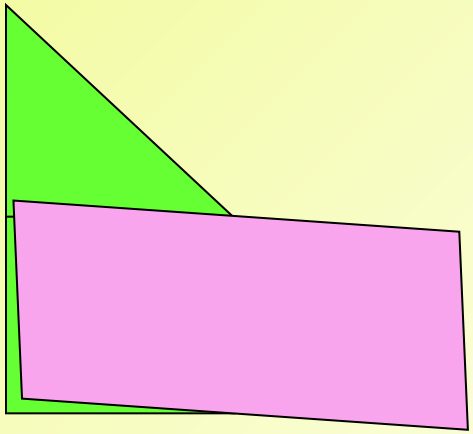

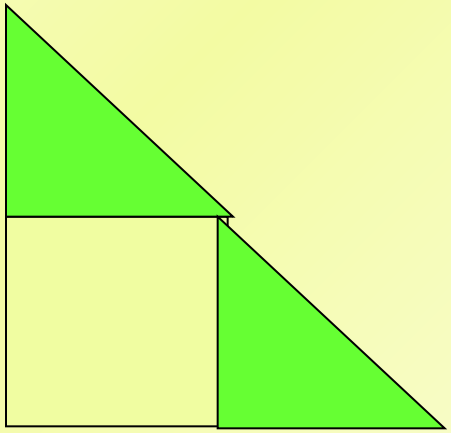

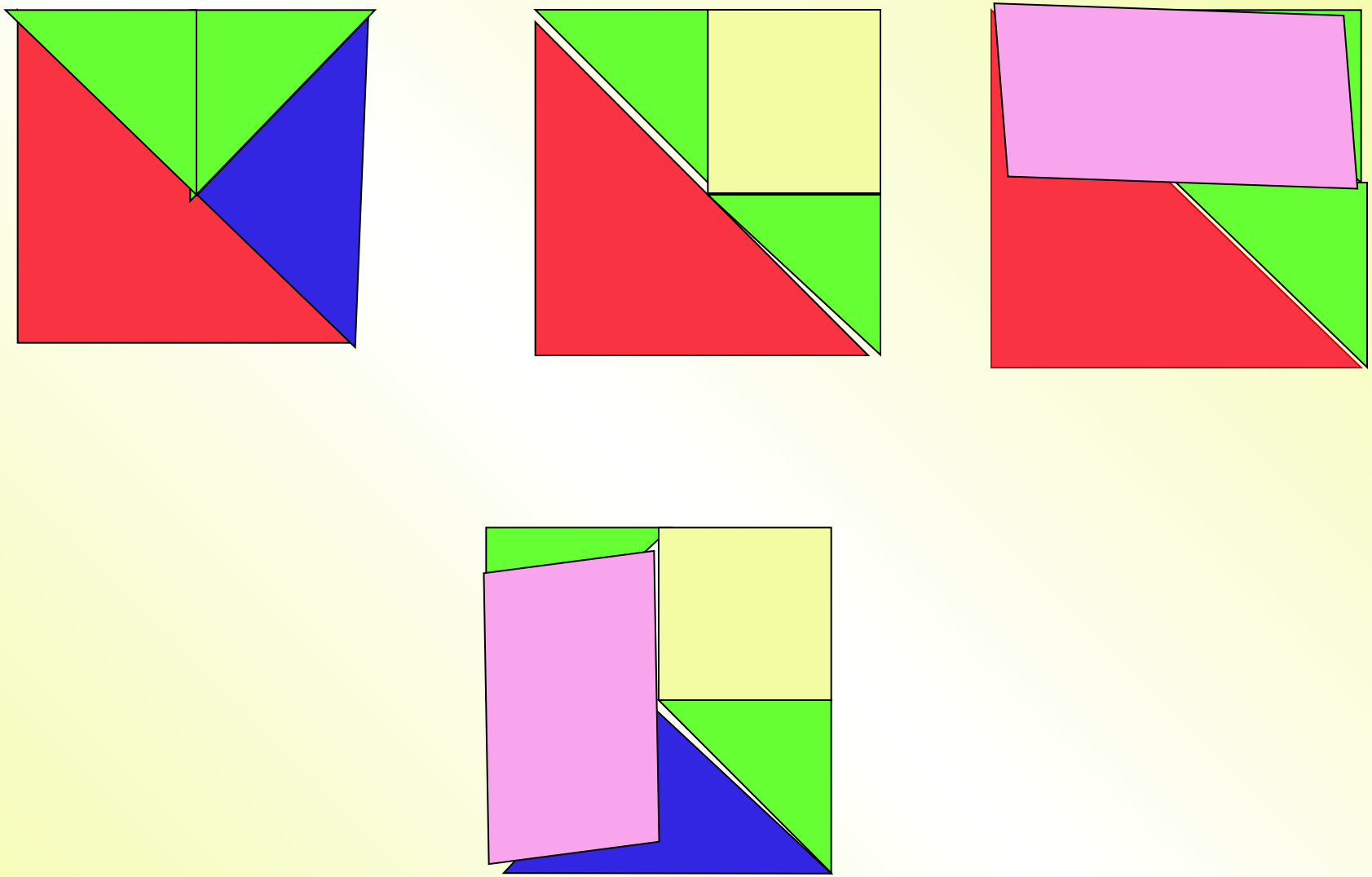

Составьте первоначальный квадрат и найдите его площадь

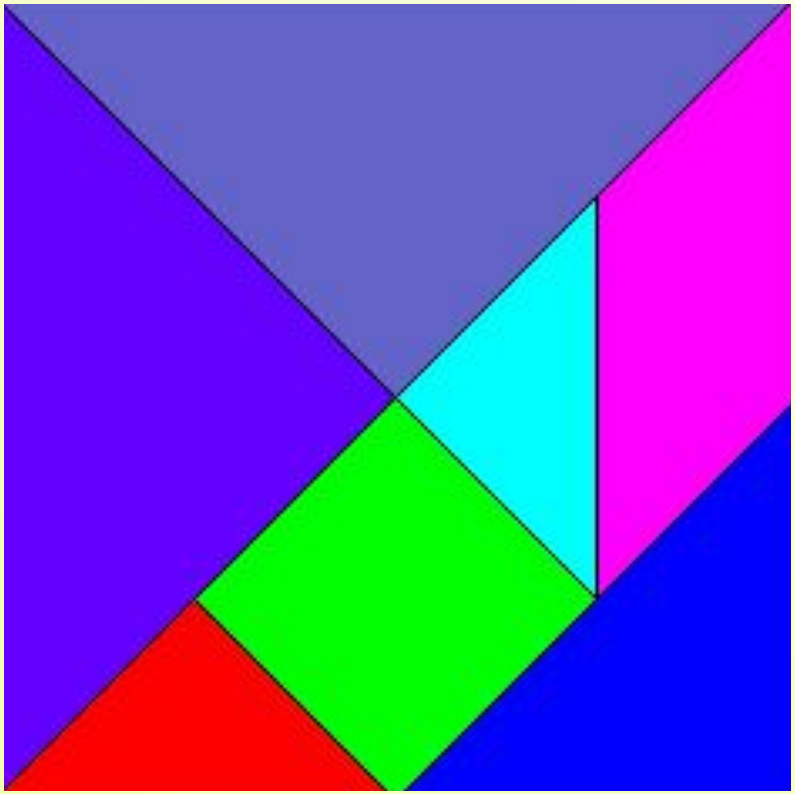

Составьте параллелограмм из пяти частей и найдите его площадь (домашнее задание)

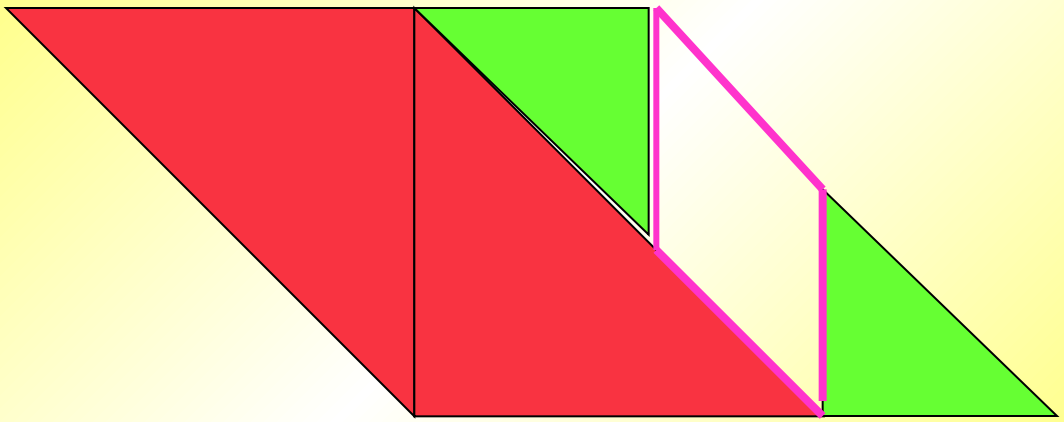