На рыбалке.

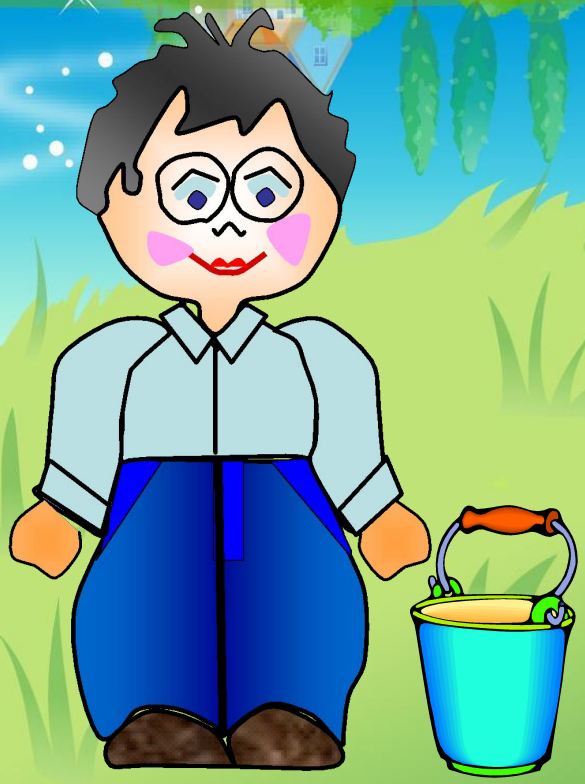

Выполнила:: **ШЕВЦОВА С.А.**
учитель начальных классов
МОУ СОШ №49 г. Волгограда

Автор иллюстраций: **Савченко Е.М.**, МОУ гимназия №1, г. Полярные Зори, Мурманская обл.

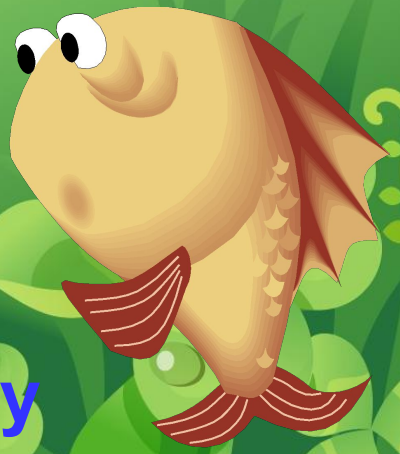

Для продолжения кликни на рыбку

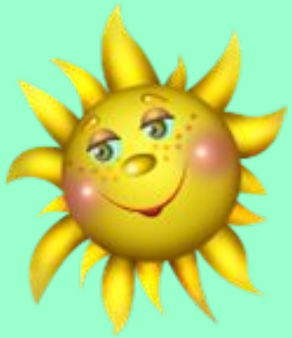

4 + 3 = ?

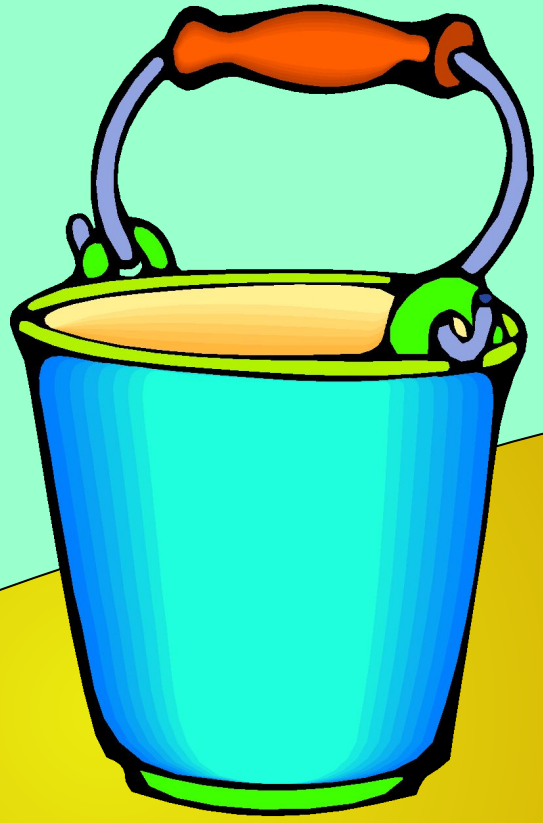

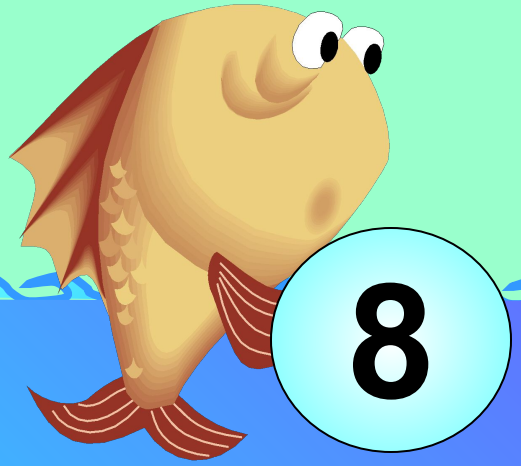

8

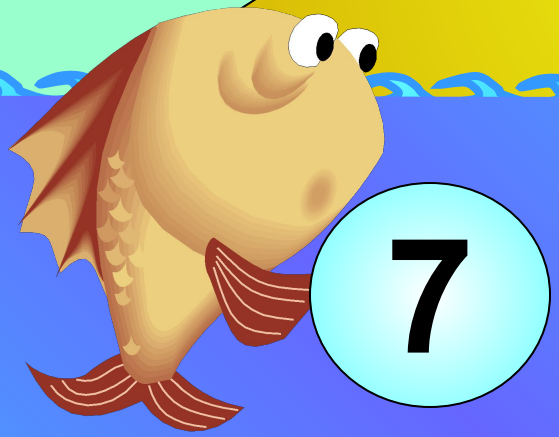

7

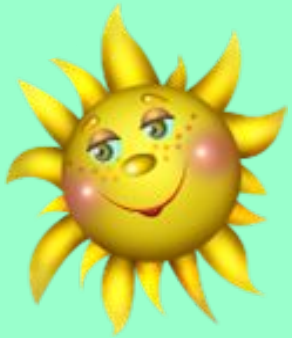

4 + 0 = ?

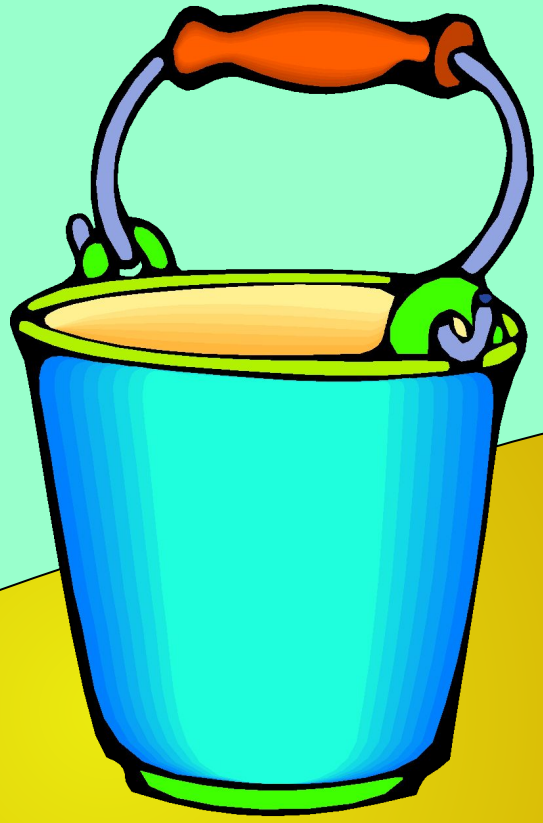

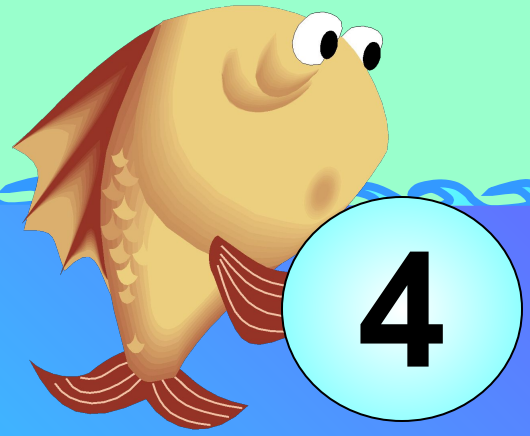

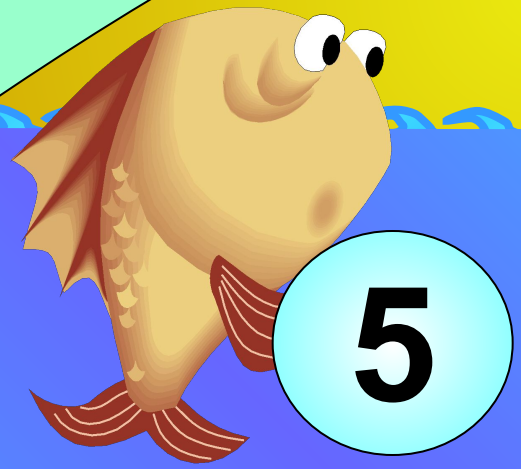

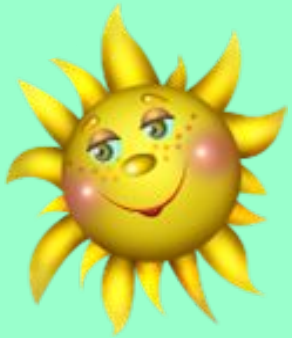

10 - 4 = ?

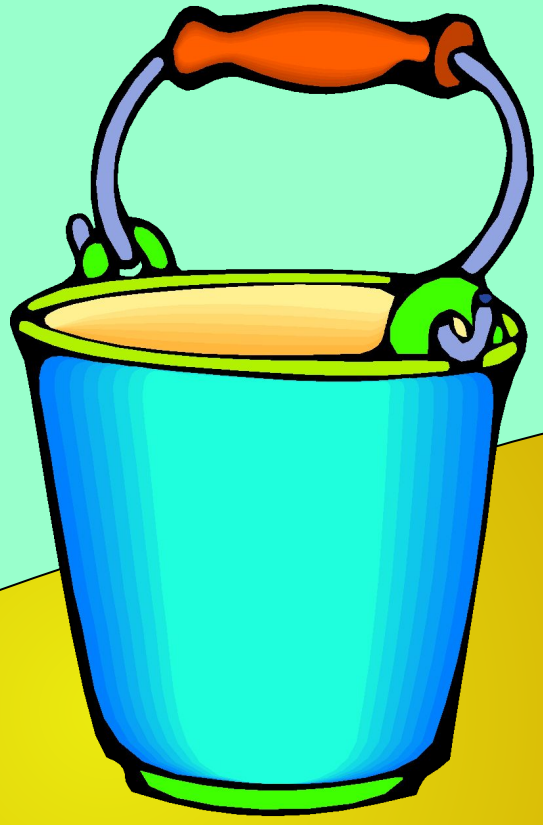

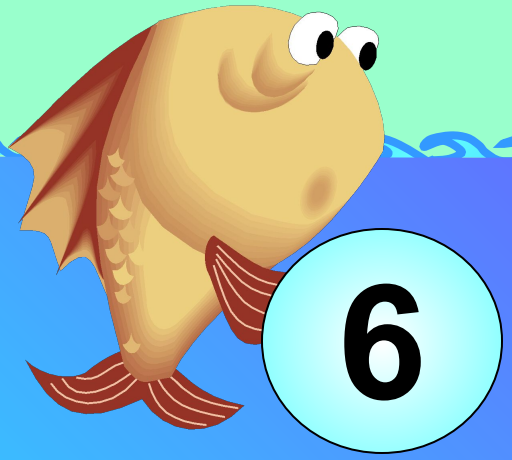

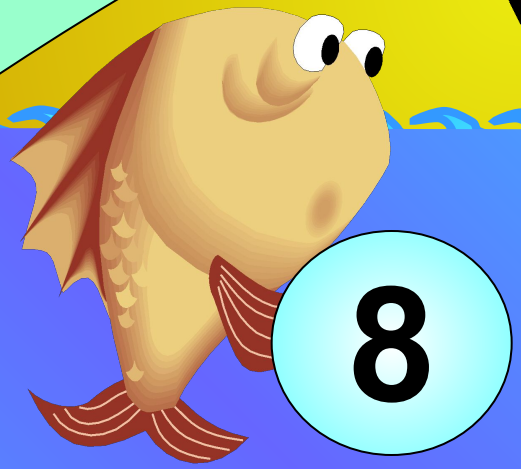

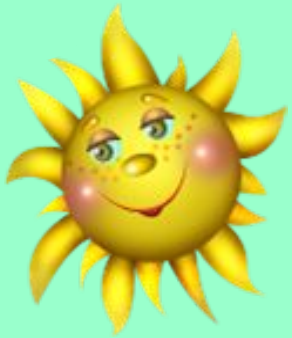

2 + 6 = ?

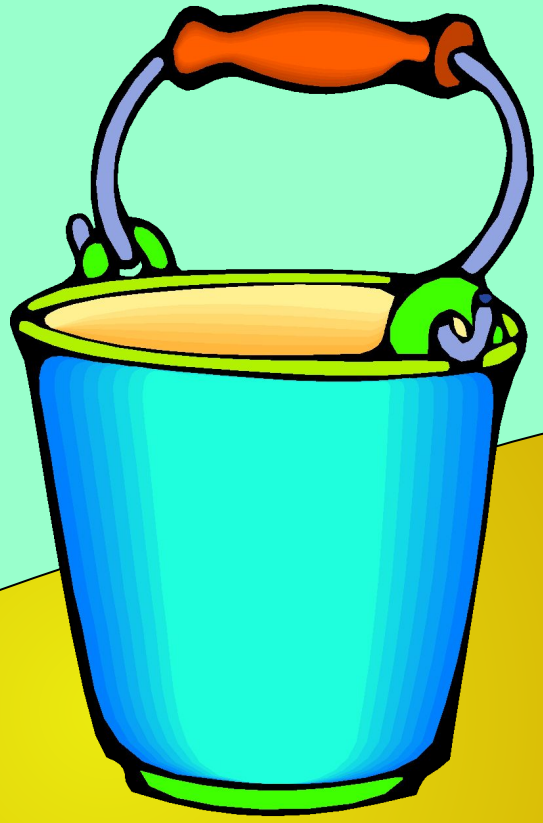

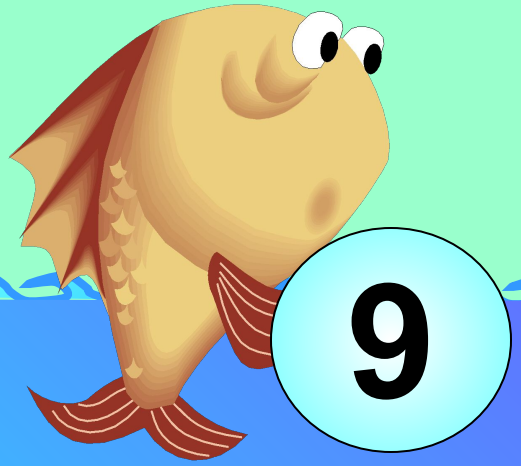

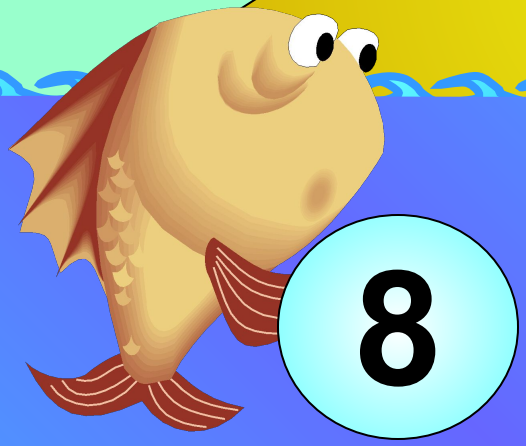

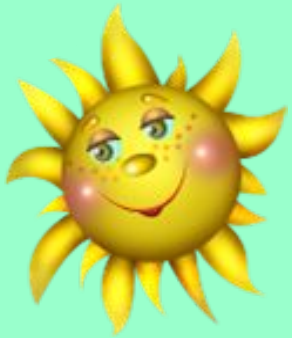

4 + 5 = ?

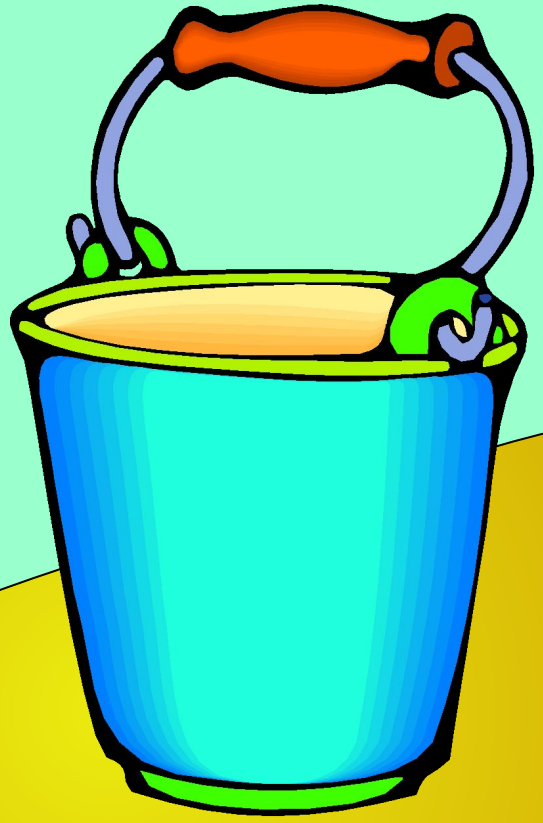

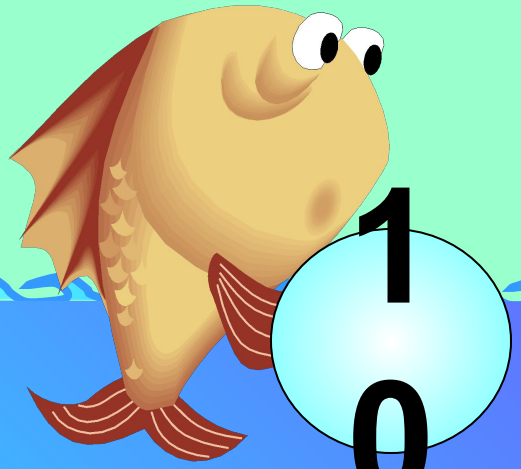

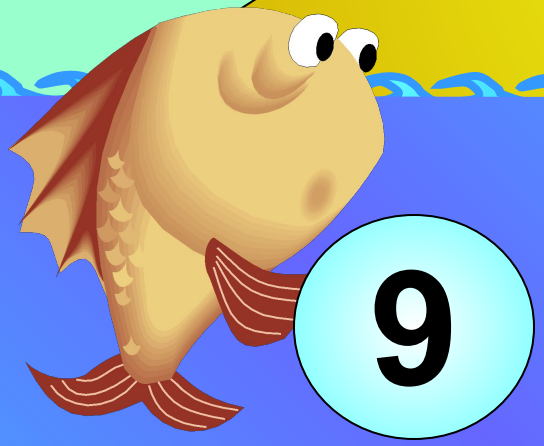

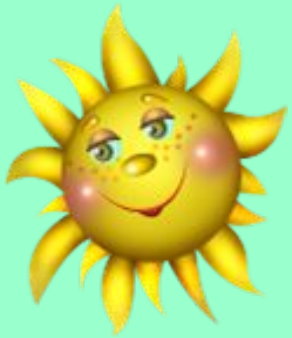

1 + 6 = ?

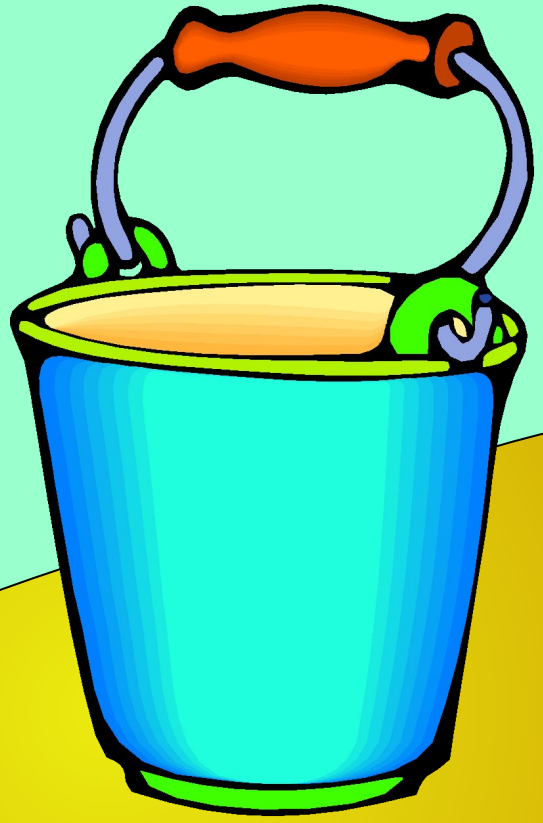

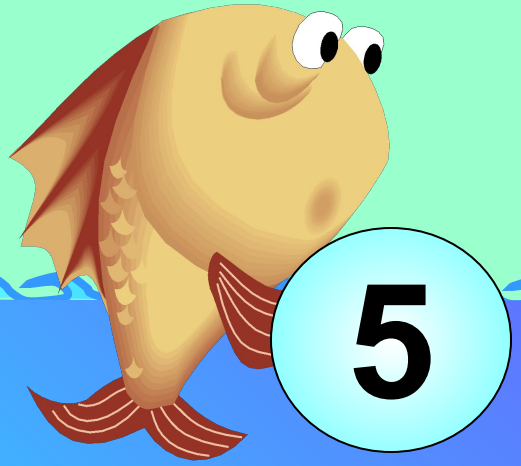

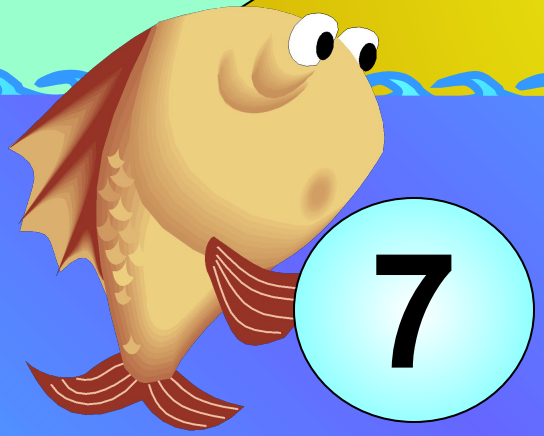

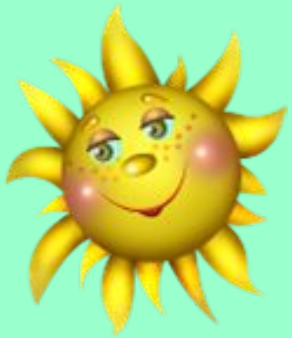

10 - 7 = ?

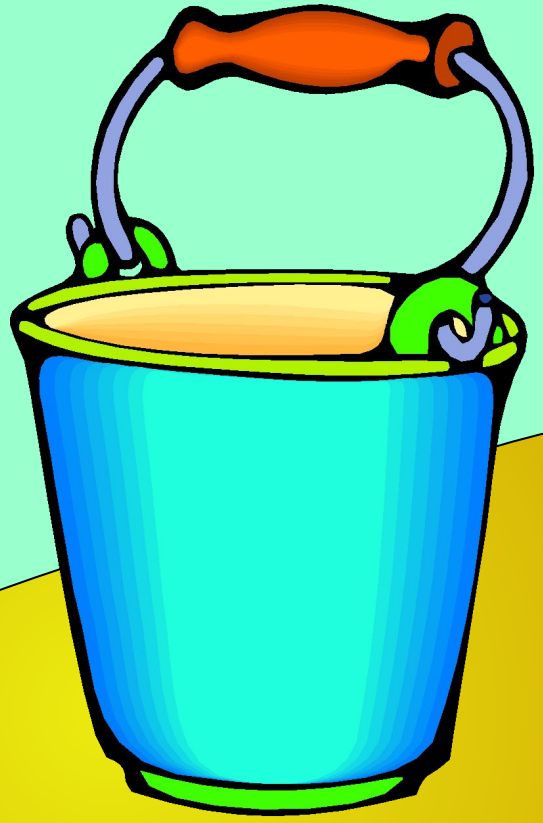

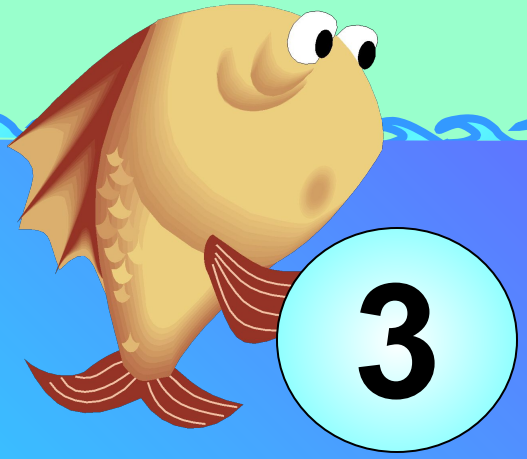

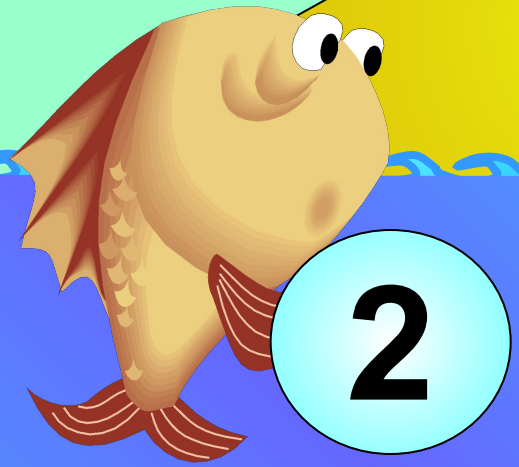

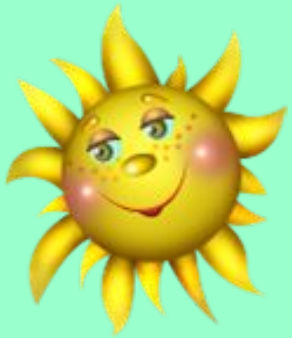

2 + 3 = ?

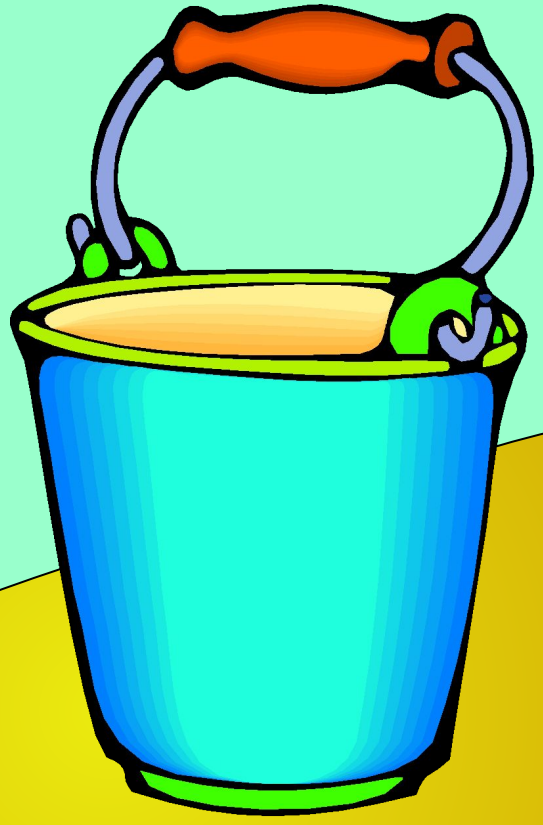

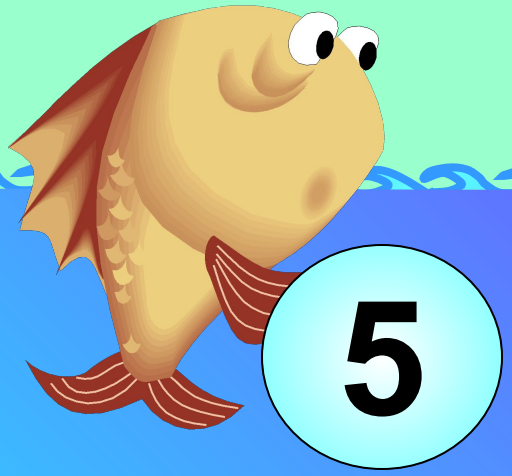

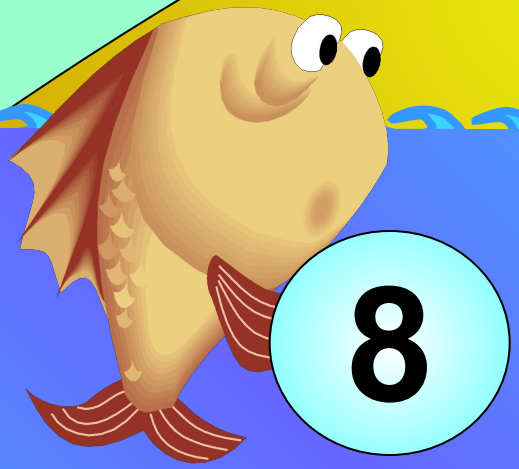

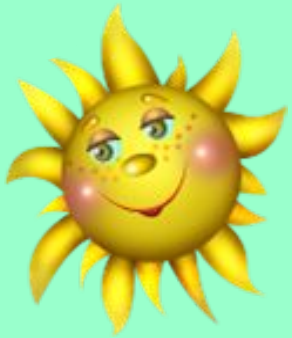

7 - 7 = ?

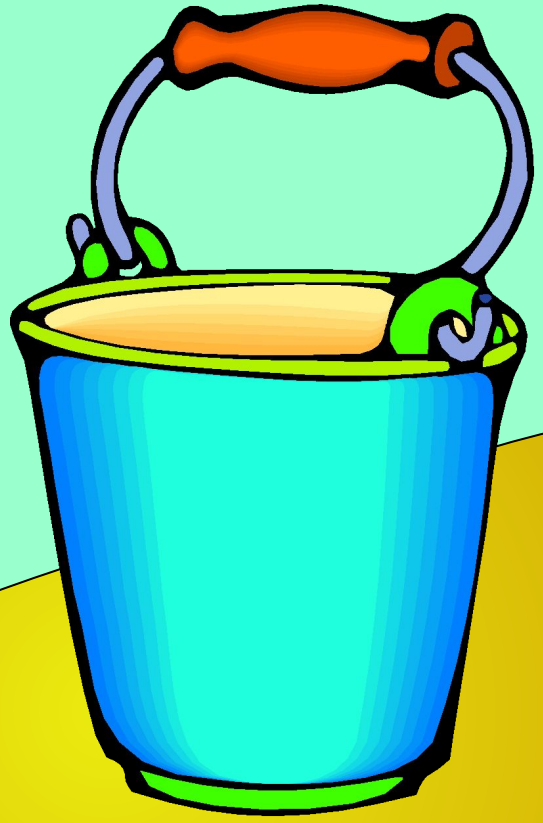

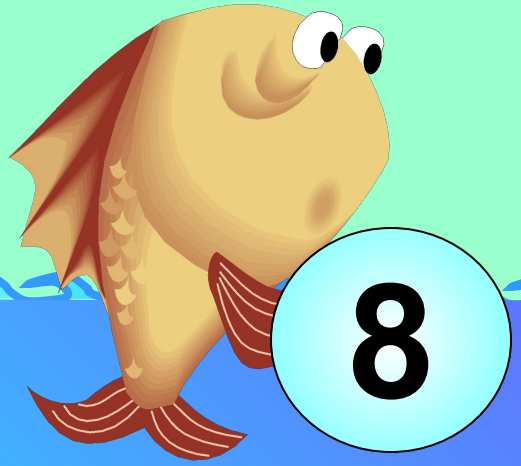

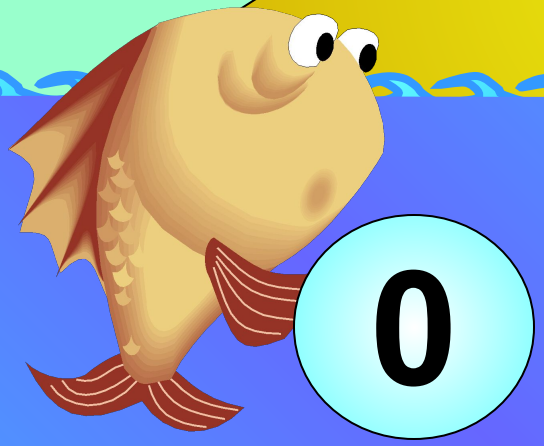

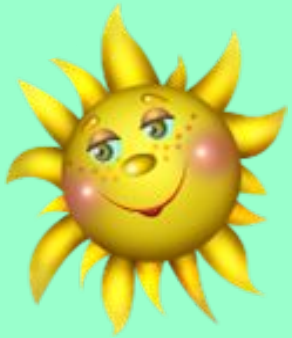

9 - 8 = ?

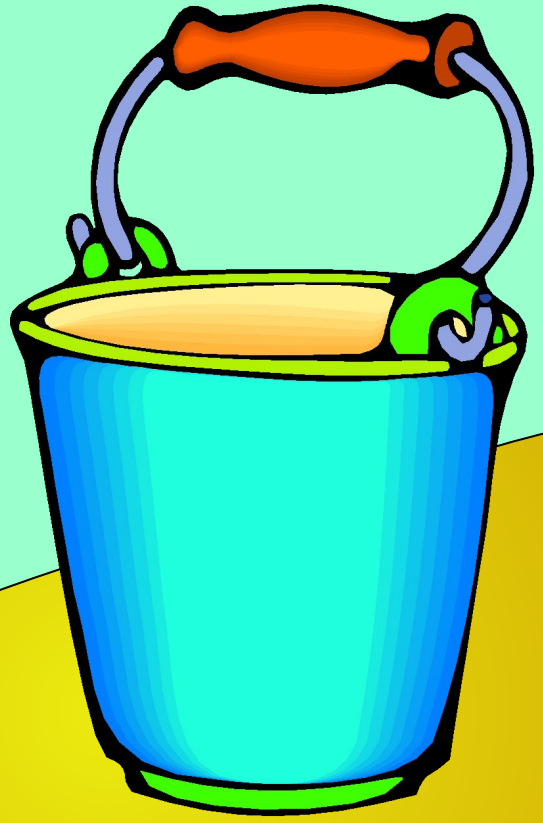

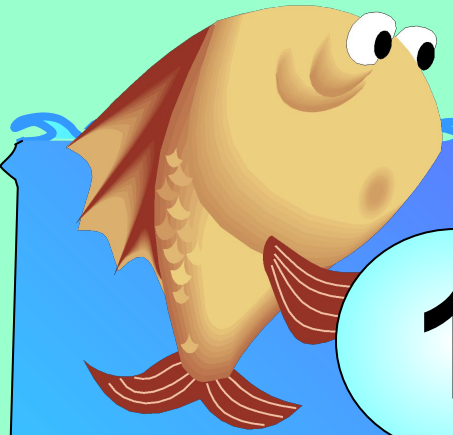

1

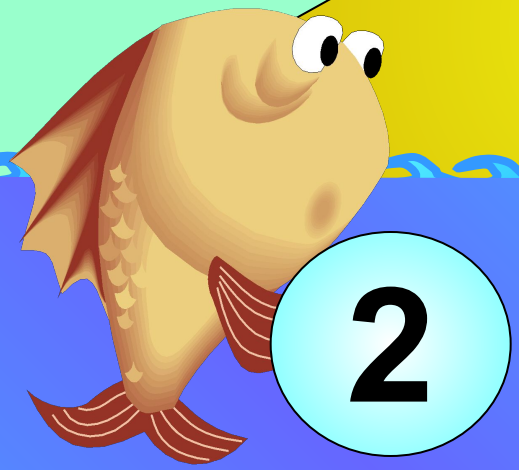

2

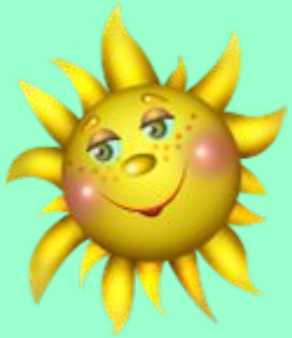

4 + 4 = ?

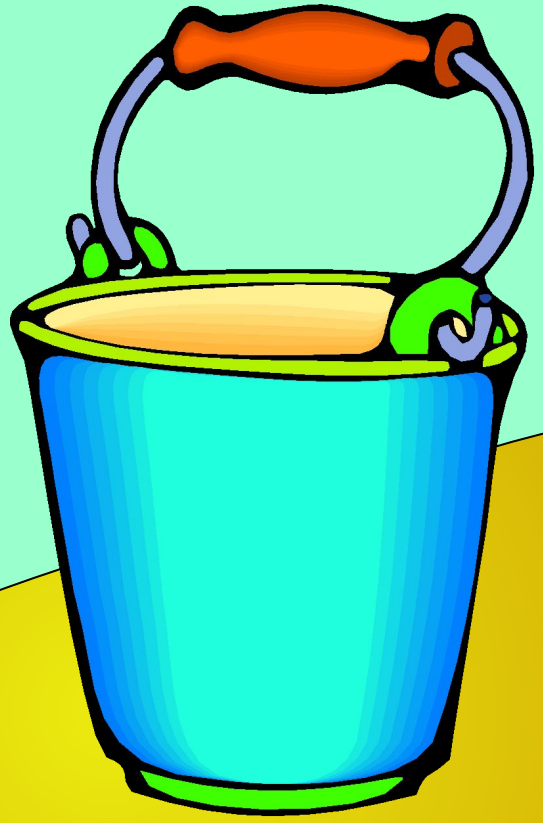

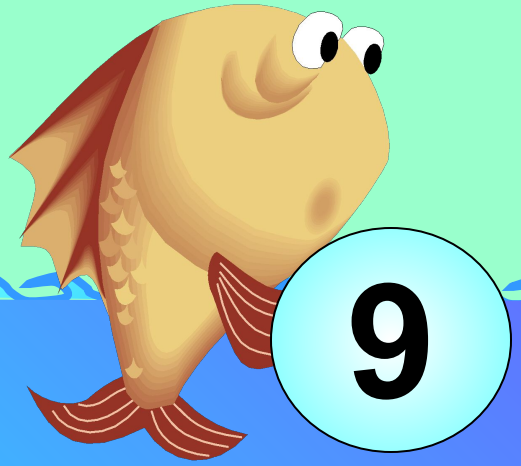

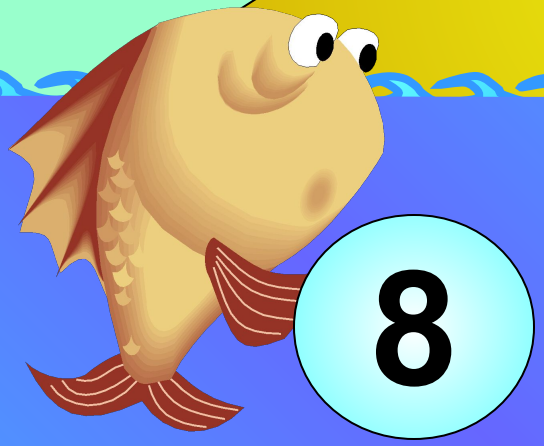

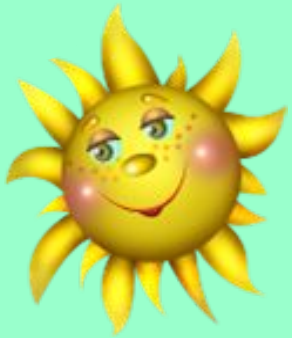

2 + 4 = ?

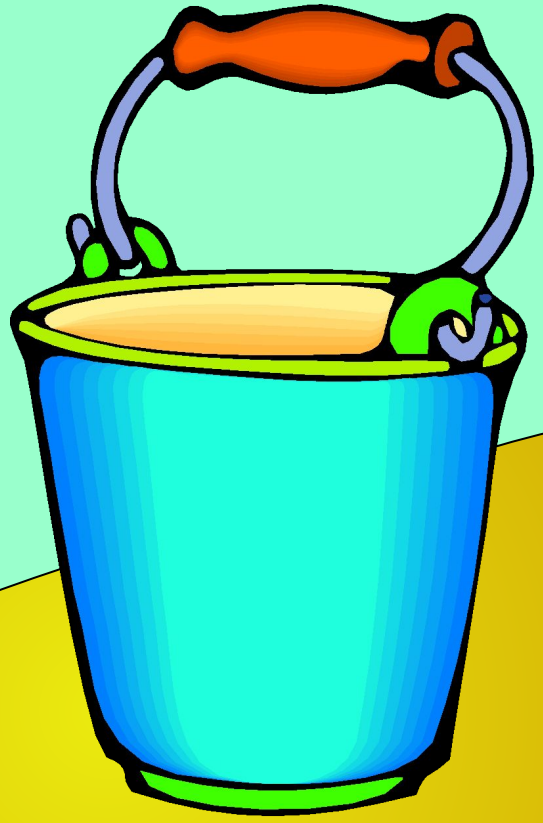

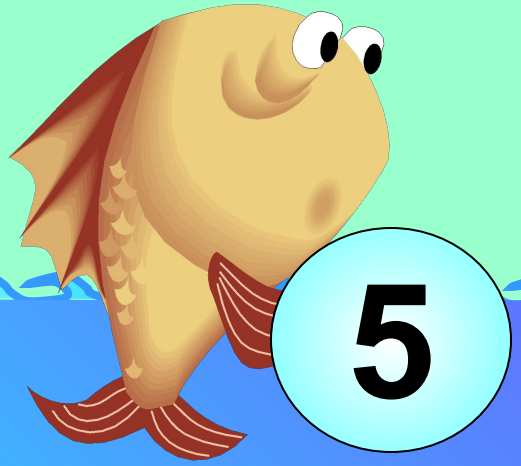

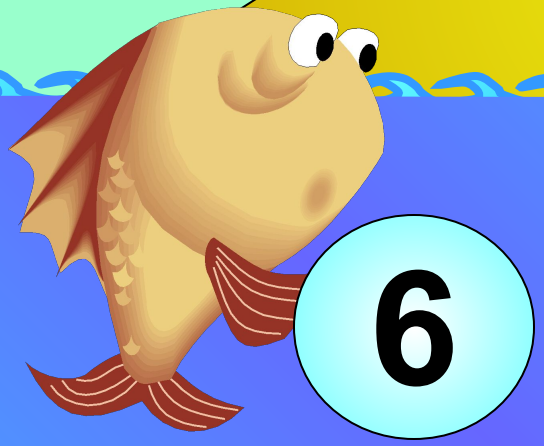

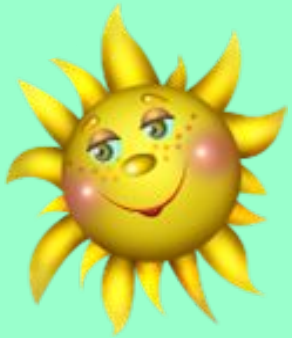

7 - 0 = ?

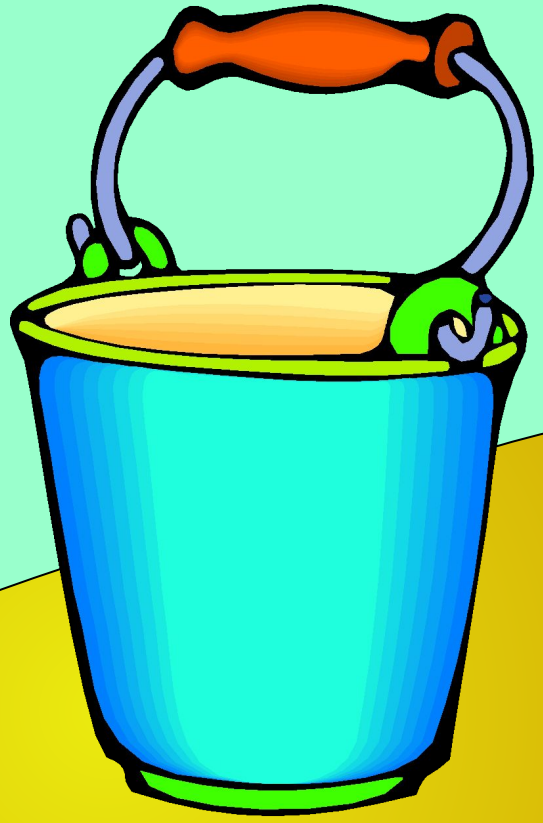

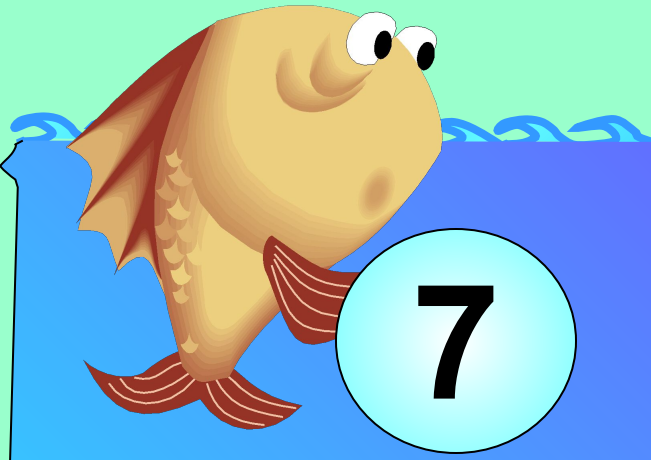

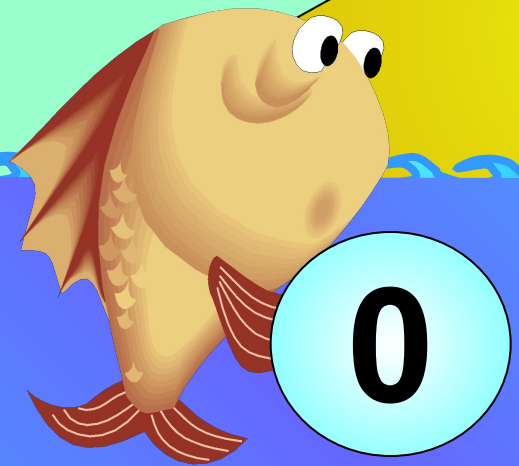

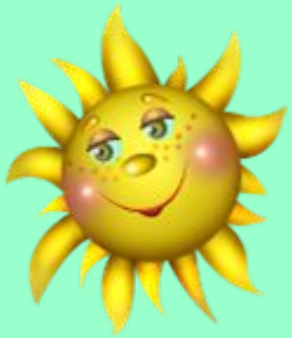

3 + 3 = ?

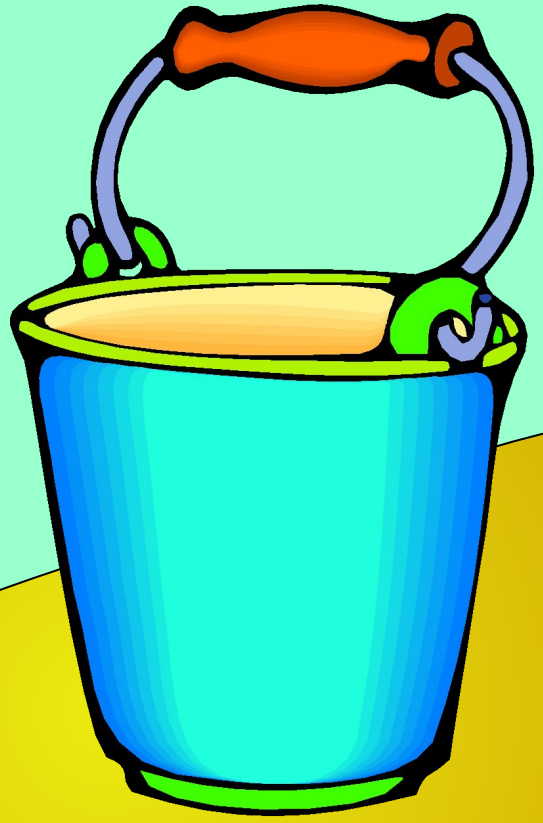

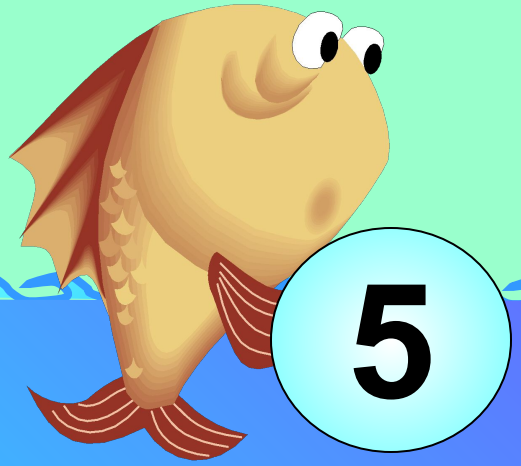

5

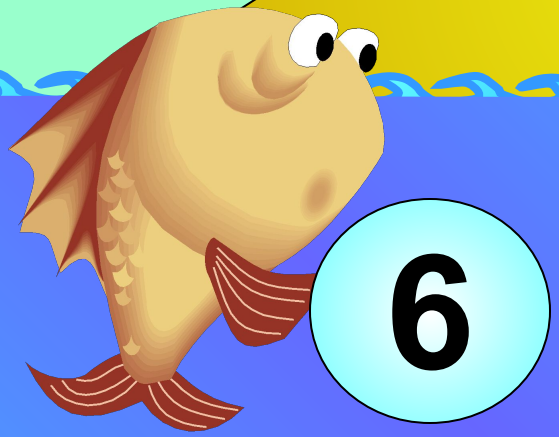

6

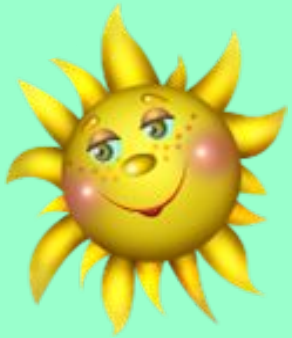

2 + 7 = ?

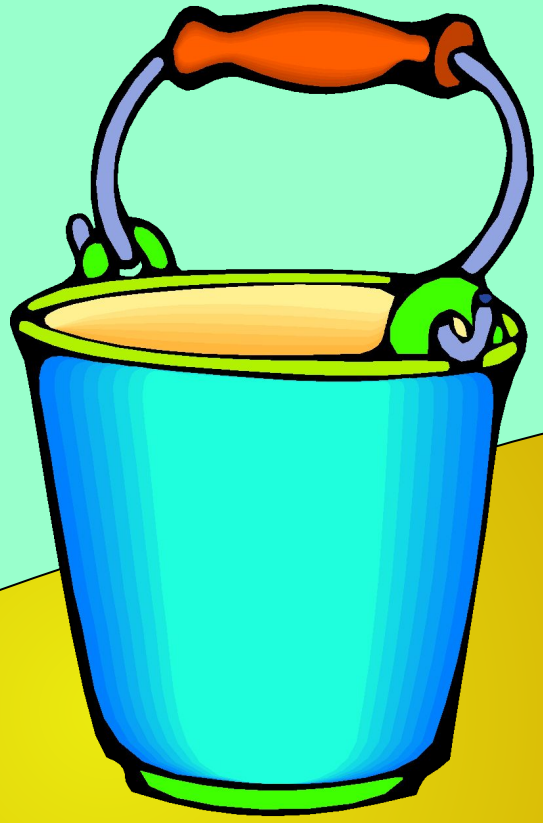

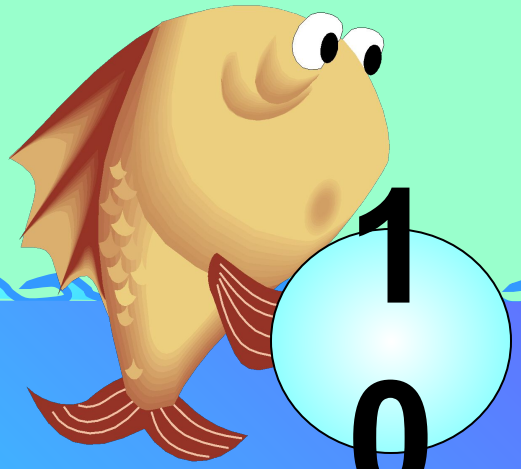

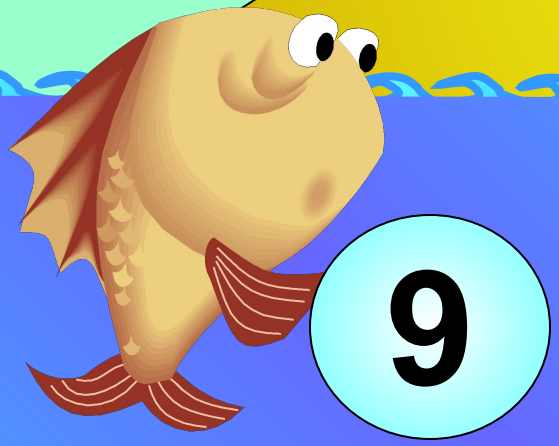

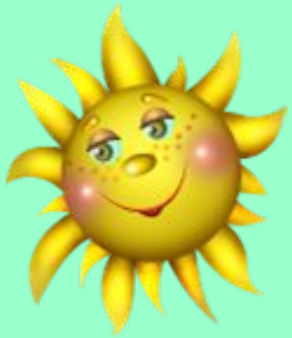

6 - 5 = ?

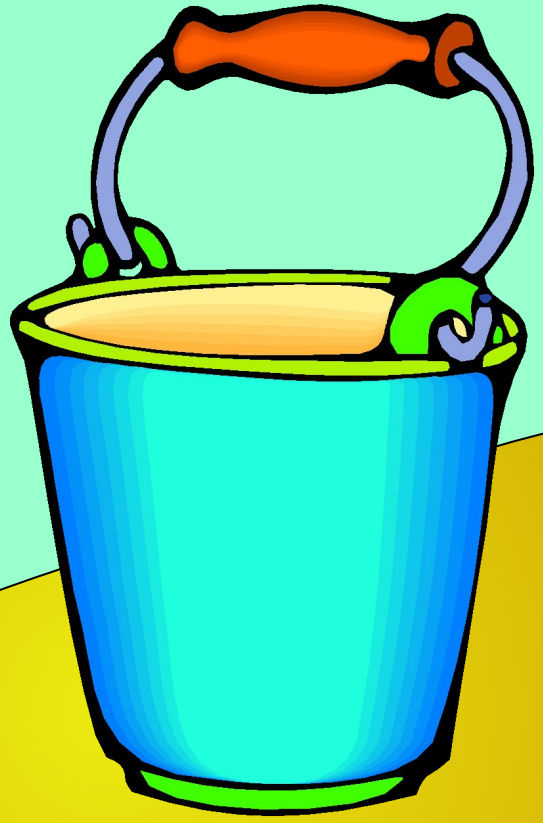

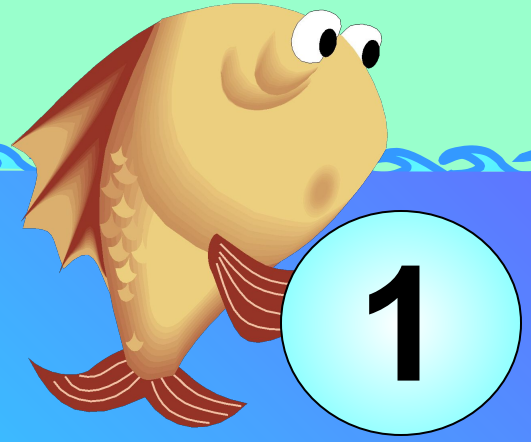

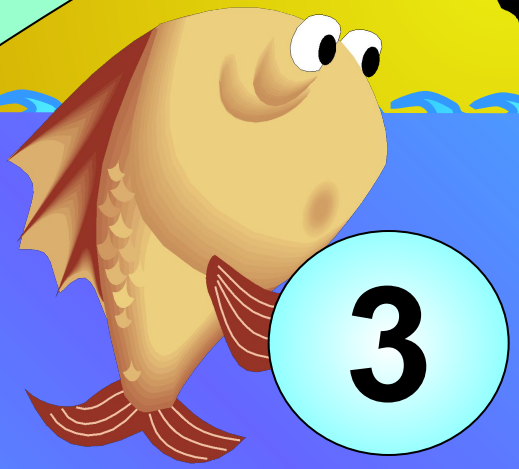

Скачали с viki.rdf.ru

Молодец!

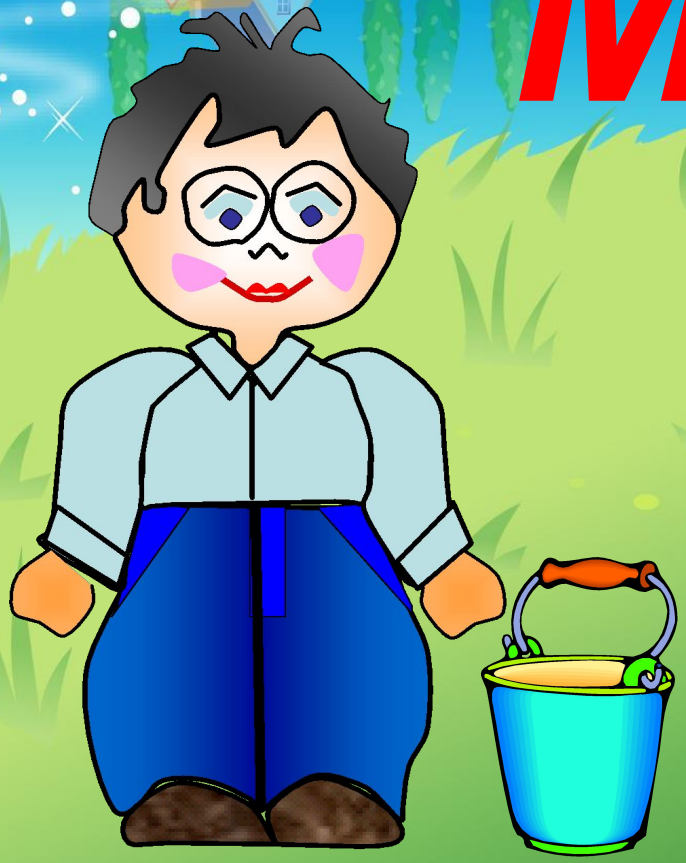

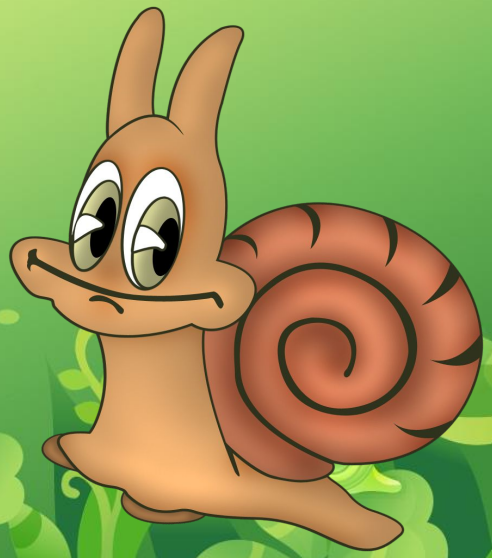